BBC

EDUCATION

RADIO

Maths 9 - 11

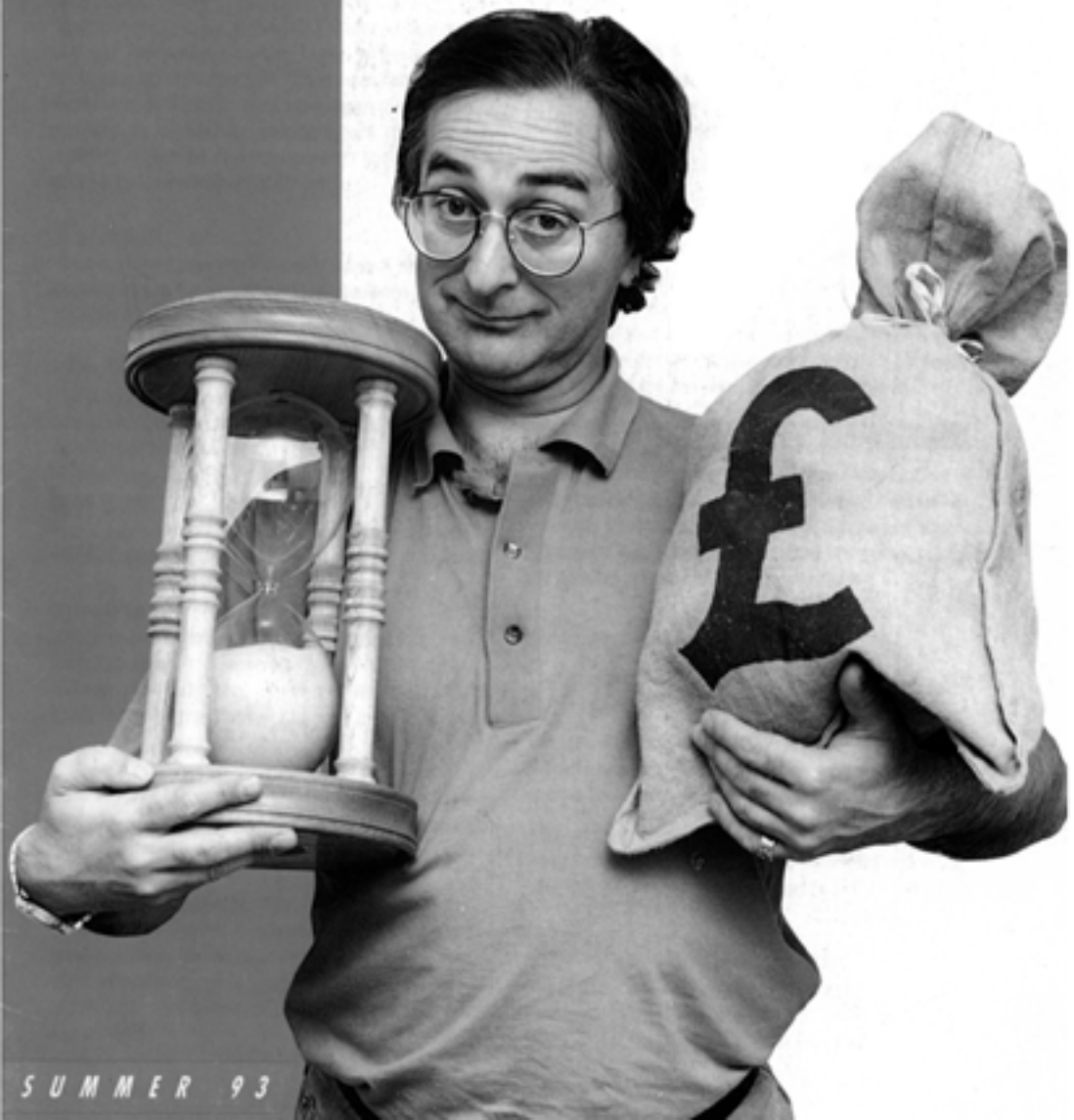

SUMMER 93

Worksheet Programme 3: Length

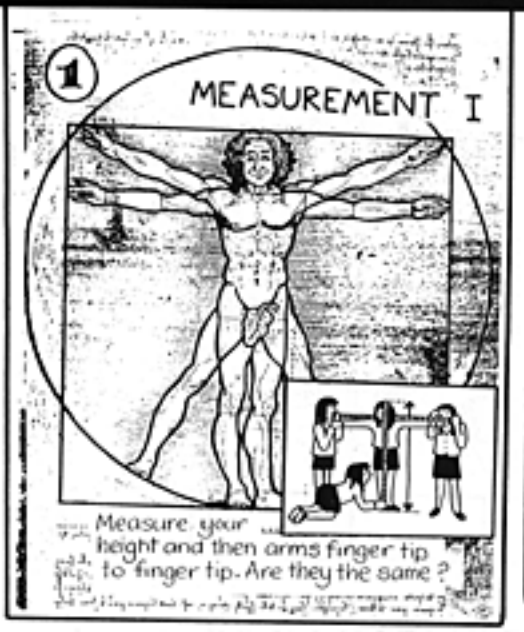

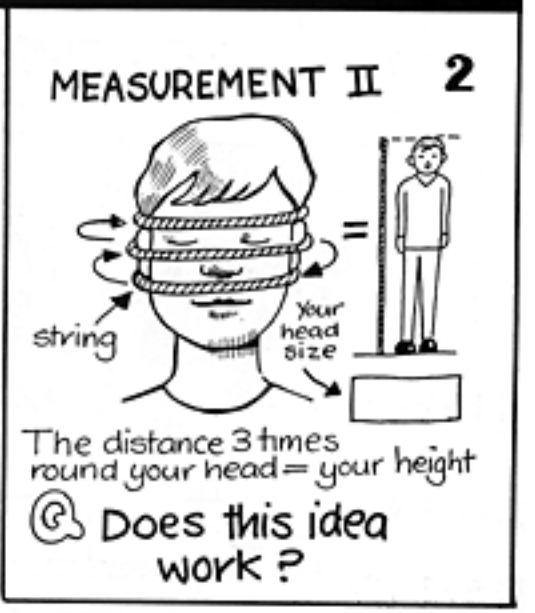

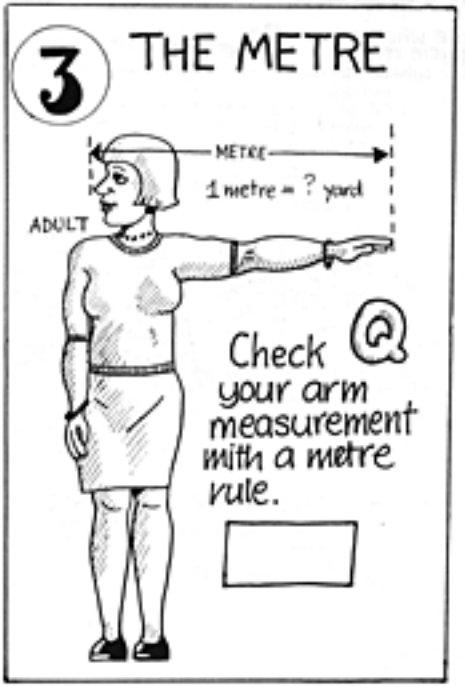

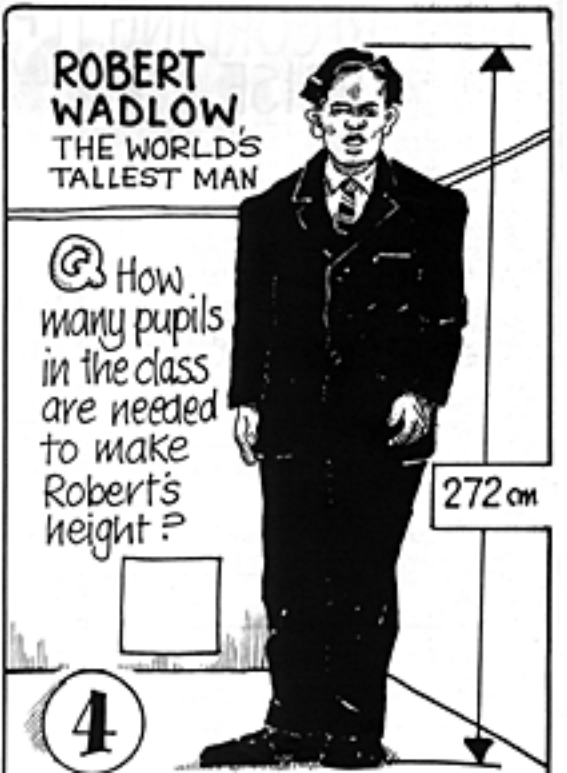

5 WHAT'S A FOOT

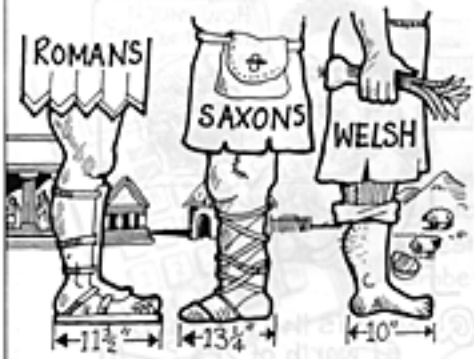

AN AVERAGE FOOT

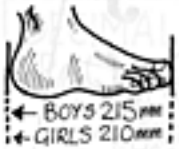

Q What is the average foot length in your class?

6 1790 METRICATION STARTS

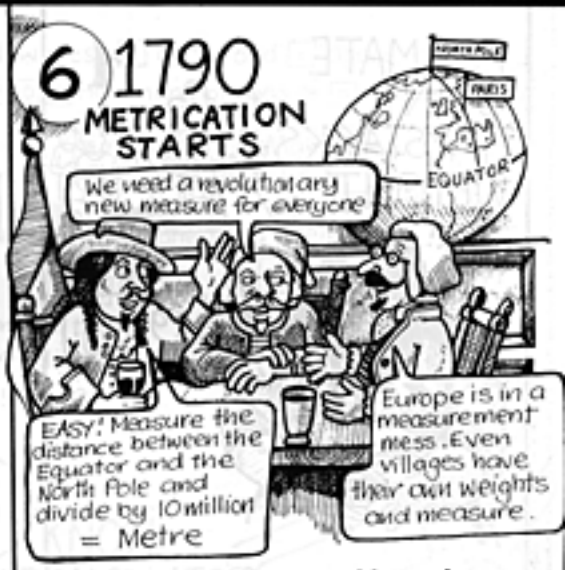

1875 The International metre at 0 degrees C is a bar of 90% Platinum 10% Iridium

7 ESTIMATING HEIGHT

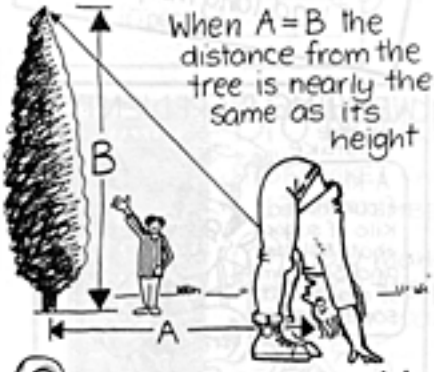

Q Estimate the height of a tree then try this idea.

8 ESTIMATE YOUR JUMP

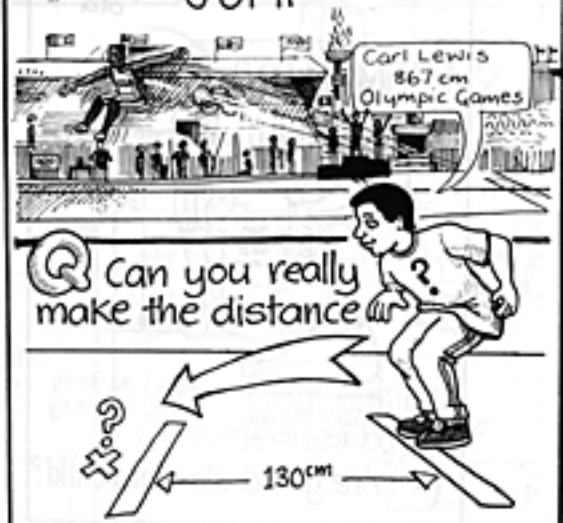

Q Can you really make the distance